_____ /40

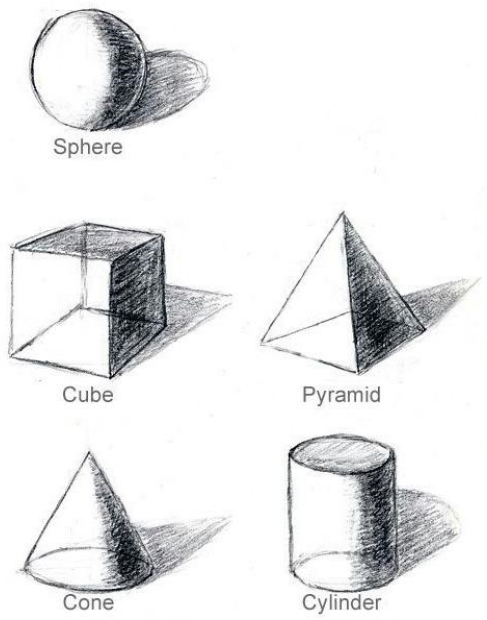

Name: _____

Write the correct form for each shape combo.

(1 pt. each)

Draw the form in the empty box & add value.

(4pts each)

○	+	○	=	
○	+	□	=	
□	+	□	=	
□	+	△	=	
△	+	○	=	

_____ /40

Organic Forms

Draw any 3 **organic** shapes & add value to create form in the boxes below.

(5 pts. each)

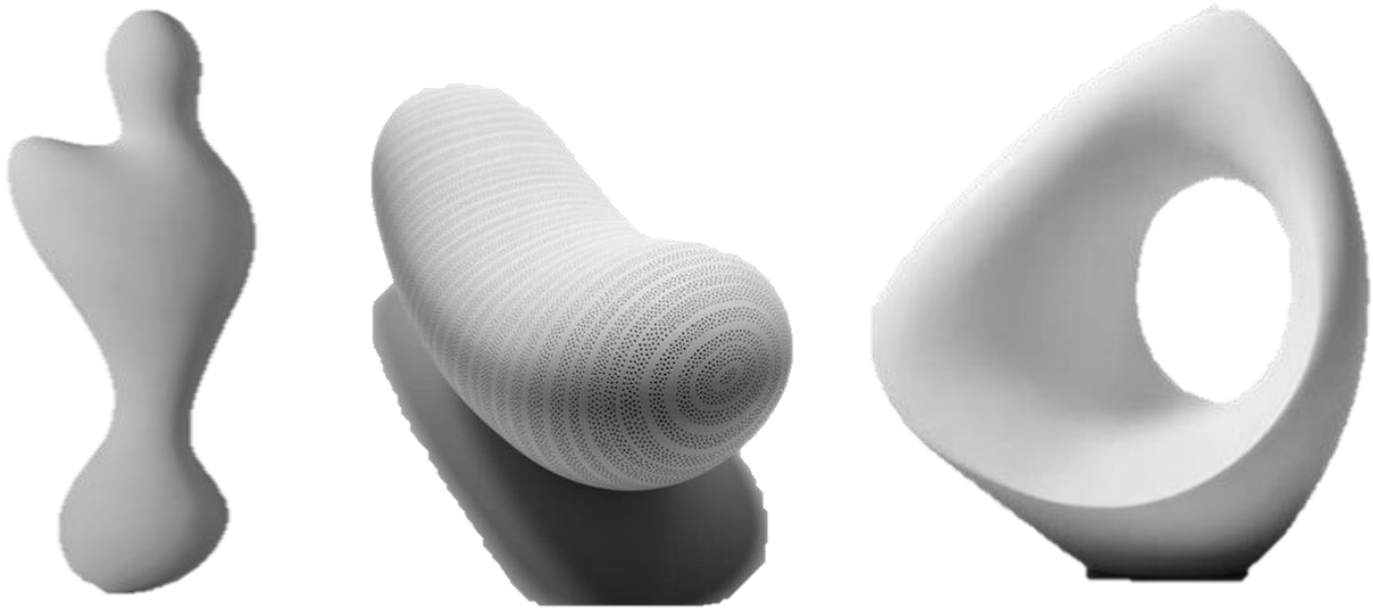

Organic form examples: